CEM143, Spring 2019, Quiz 5 **Name:**
Section No. **Student PID:**

1. **(4 Pts, 2 pts each) Provide the structure for the following compounds.**

a) (R)-3-hydroxycyclohexanone

b) Acetaldehyde

2. **(4 Pts, 2 pts each) Give the IUPAC name for the following compounds.**

a)

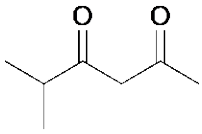

b)

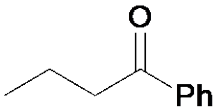

3. **(6 Pts, 2 pts each) Complete the following chemical transformations.**

a)

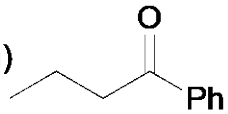

$\xrightarrow[\text{2) } H_3O^+]{\text{1) } CH_3CH_2Br}$

b)

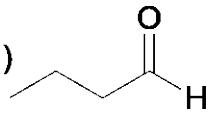

$\xrightarrow[\text{HCl}]{\text{KCN}}$

c)

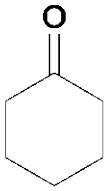

$\xrightarrow[\text{2) } H_3O^+]{\text{1) } LiAlH_4}$

4.

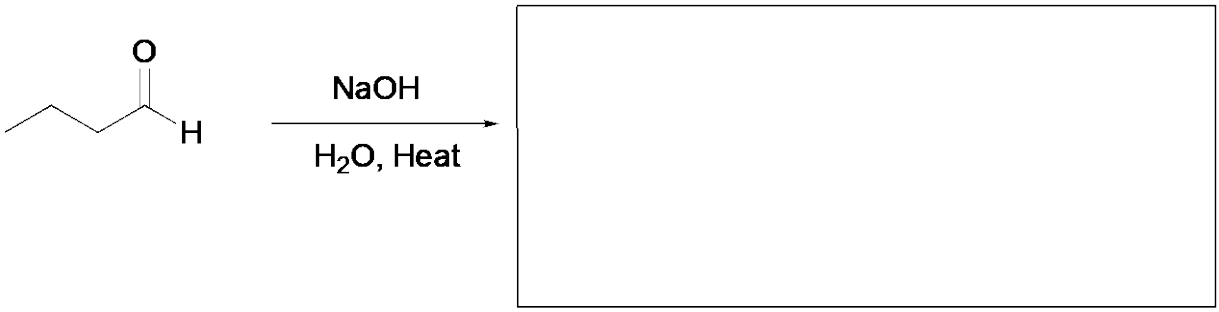

(6 Points total) Provide a stepwise mechanism for the following Aldol condensation reaction.

Product (2 Points)

Mechanism (4 Points):