**Summer 2018** **Name:**
**CEM143, Quiz 4, 25 points** **PID**

1. (**6 Points, 2 pt. each**) Draw the structure for the following common names.

| A) Chloroform | B) Isobutyl bromide | C) Allyl bromide |
|---|---|---|
| | | |

2. (**15 Points**) Complete the following Elimination/Substitution reactions by filling the boxes with the appropriate organic major products.

A)

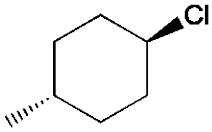


$CH_3ONa$ → $S_N2$

Show sterechemistry

B)

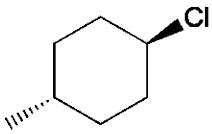


$CH_3ONa$ → $S_N1$

+

Show sterechemistry

Show sterechemistry

C)

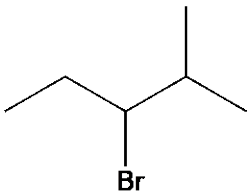


$CH_3ONa$ → $E_2$ Reaction

D)

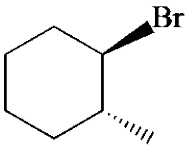


$CH_3OH$ → $E_1$ Reaction

3.

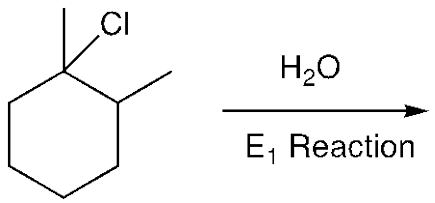

(4 Points) Provide all posibble elimination products for the following reaction and indicate which is the major product.