Problem Set 8
Chapter 7, Alkynes

1.

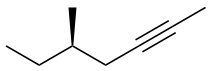

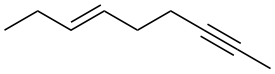

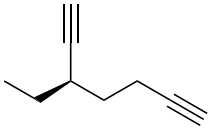

Name the following compounds (include stereochemistry when appropriate).

2.

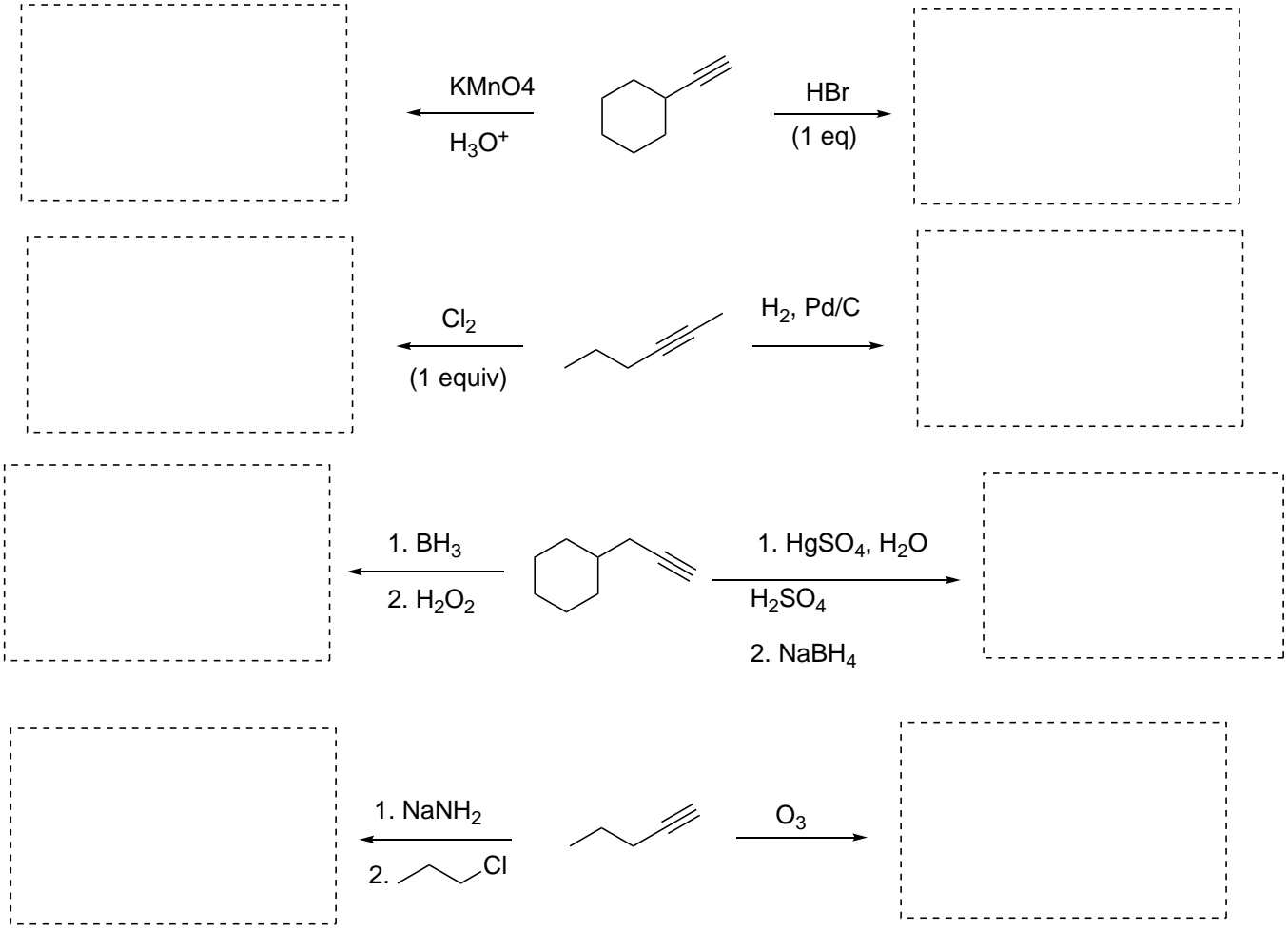

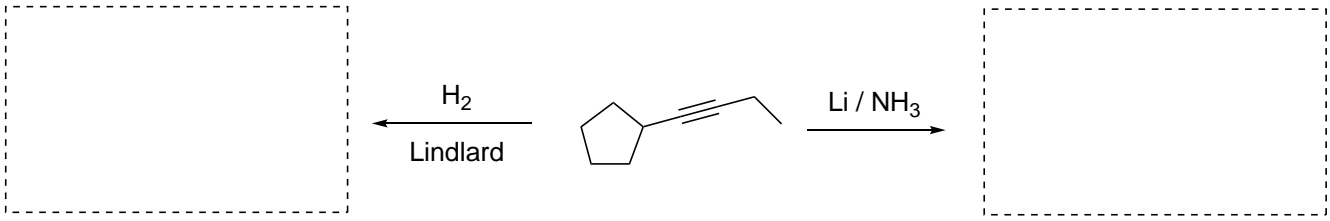

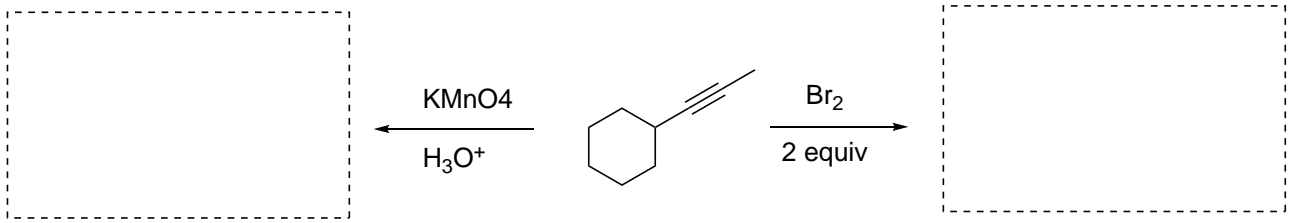

Provide the major organic products for the following reactions.

3.

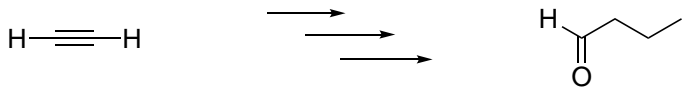

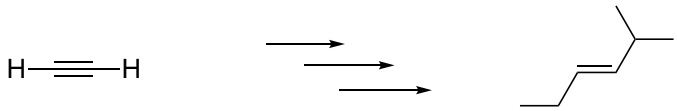

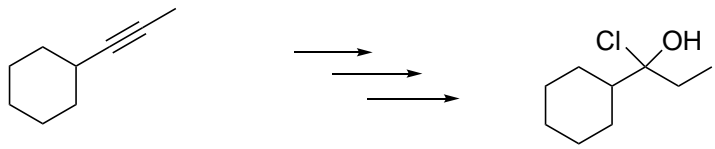

Propose a route for the following synthesis problems.